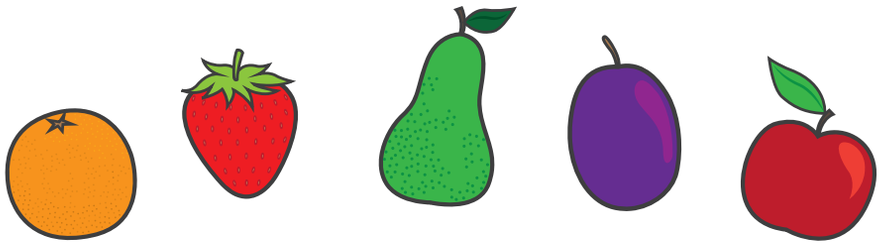

The Very Hungry Caterpillar

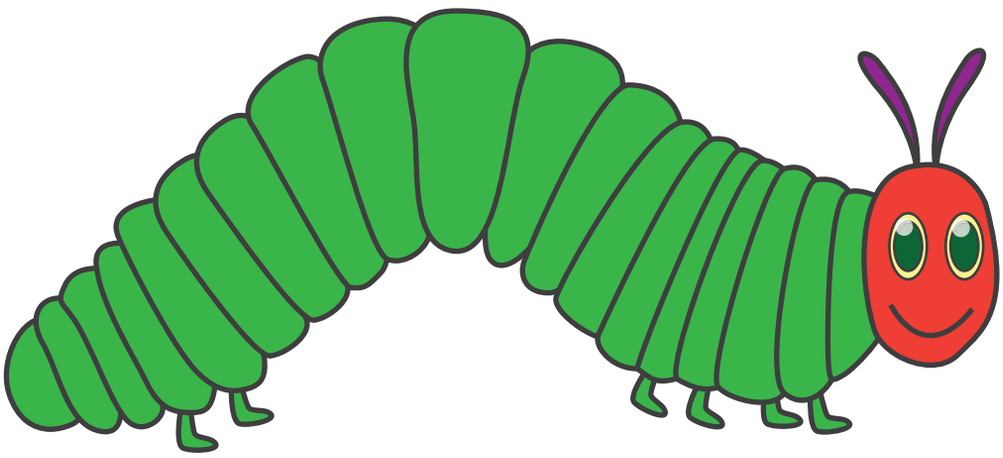

This book belongs to: _____

The Very Hungry Caterpillar Counting and Tracing Sheet

Trace the bodies for the caterpillars.
How many pieces can you count?

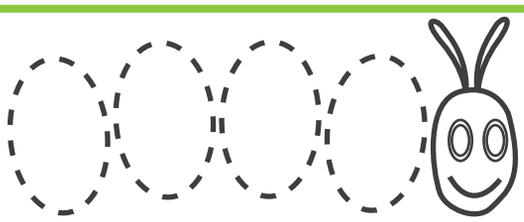

4

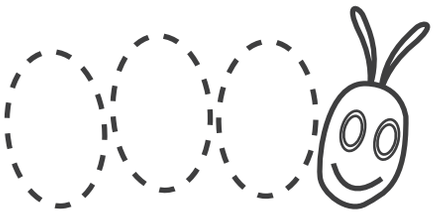

_____

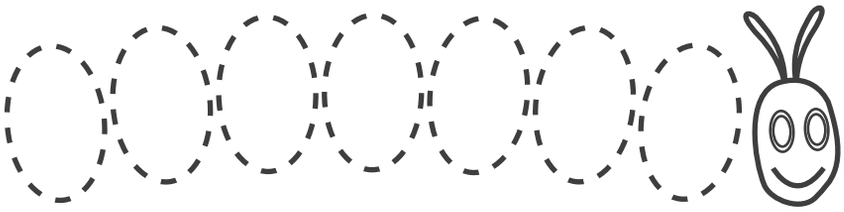

_____

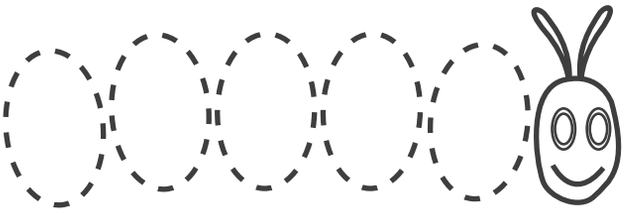

_____

Now draw your own caterpillar.

How many pieces did you use? _____

The Very Hungry Caterpillar Pattern Sheet

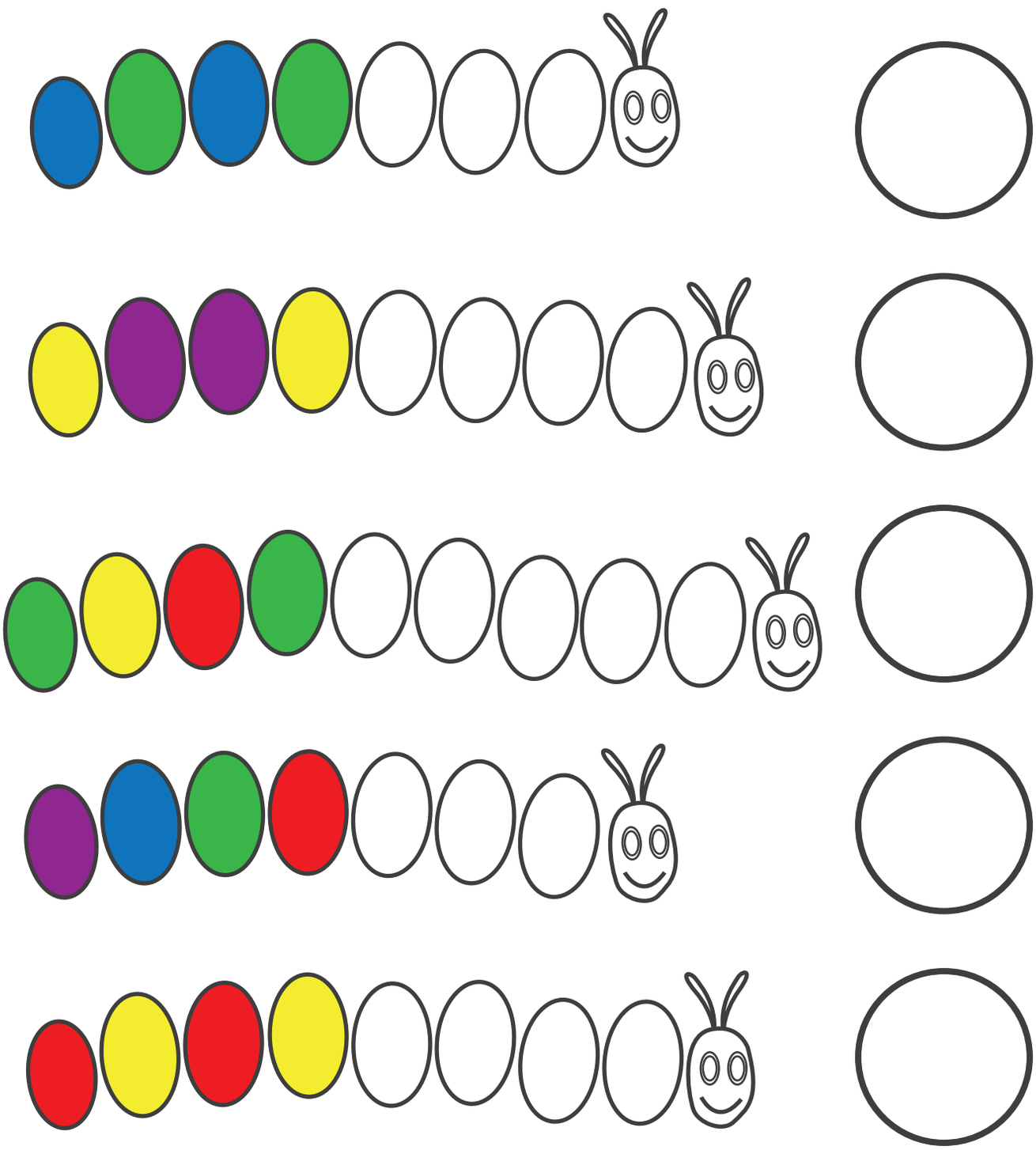

Continue the patterns below.

The Very Hungry Caterpillar Numbers and Counting Sheet

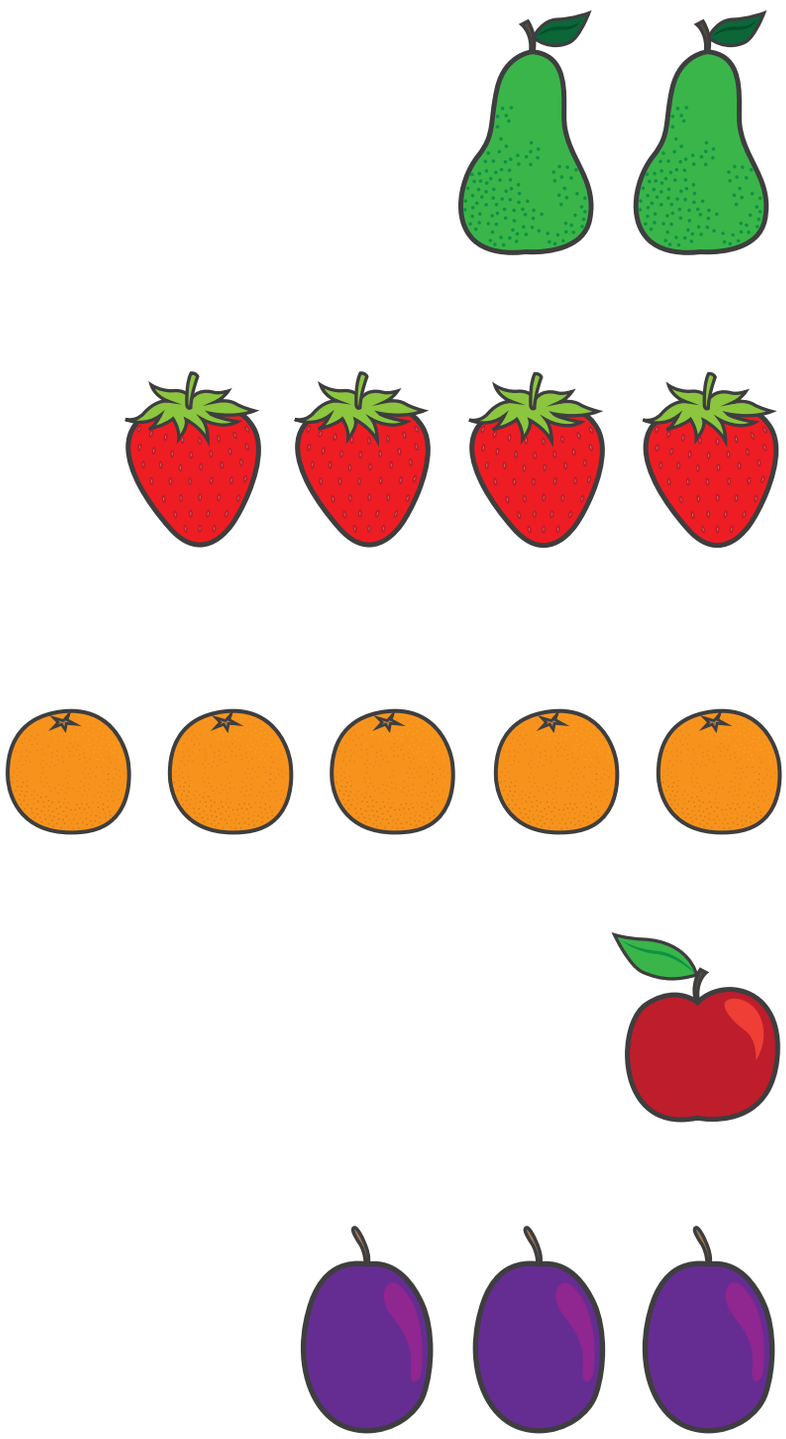

Can you draw a line from the number to the correct amount of fruit?

1

2

3

4

5

The Very Hungry Caterpillar Counting Sheet

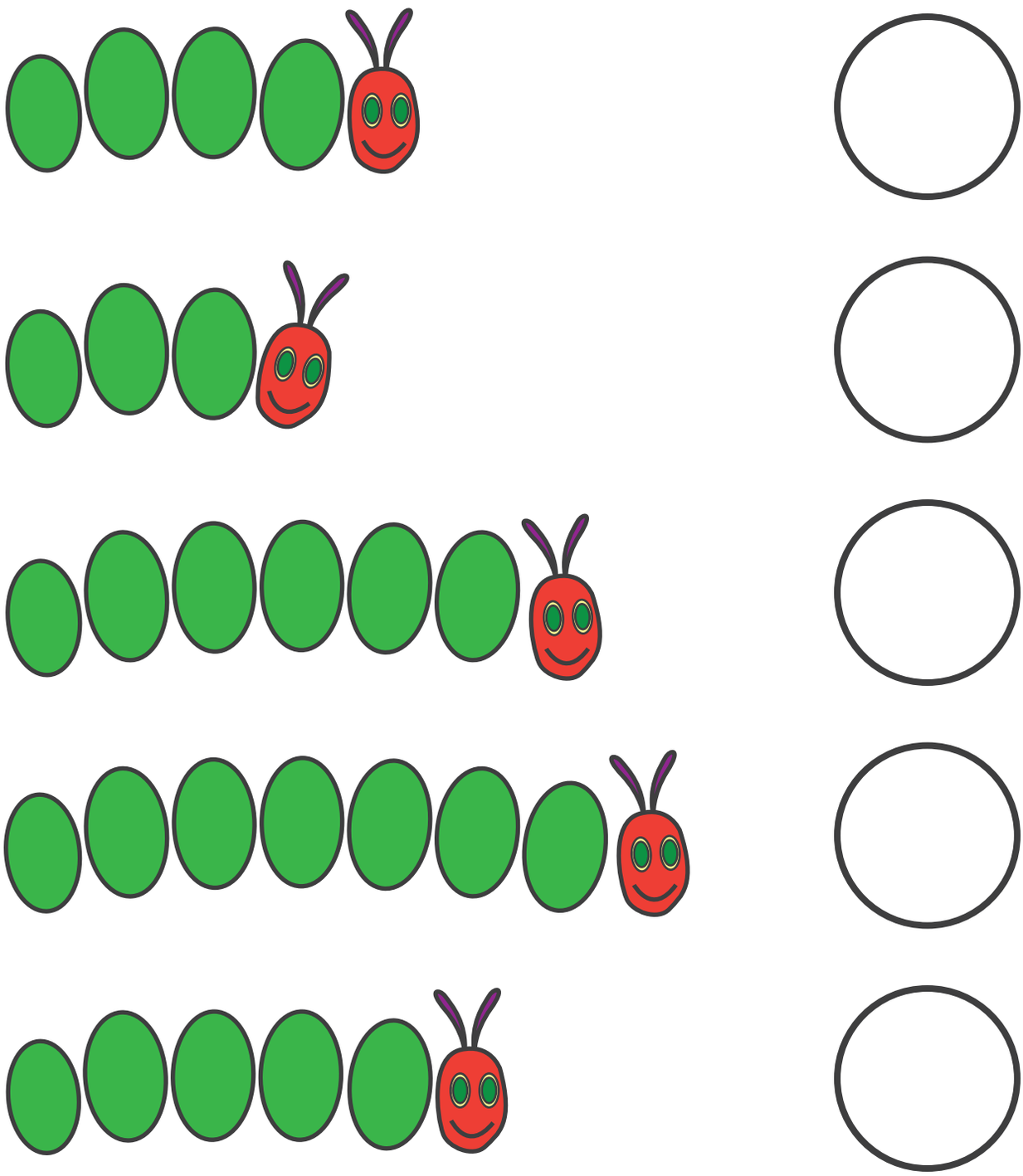

Can you count how many pieces the caterpillar has on its body?

The Very Hungry Caterpillar Addition Sheet

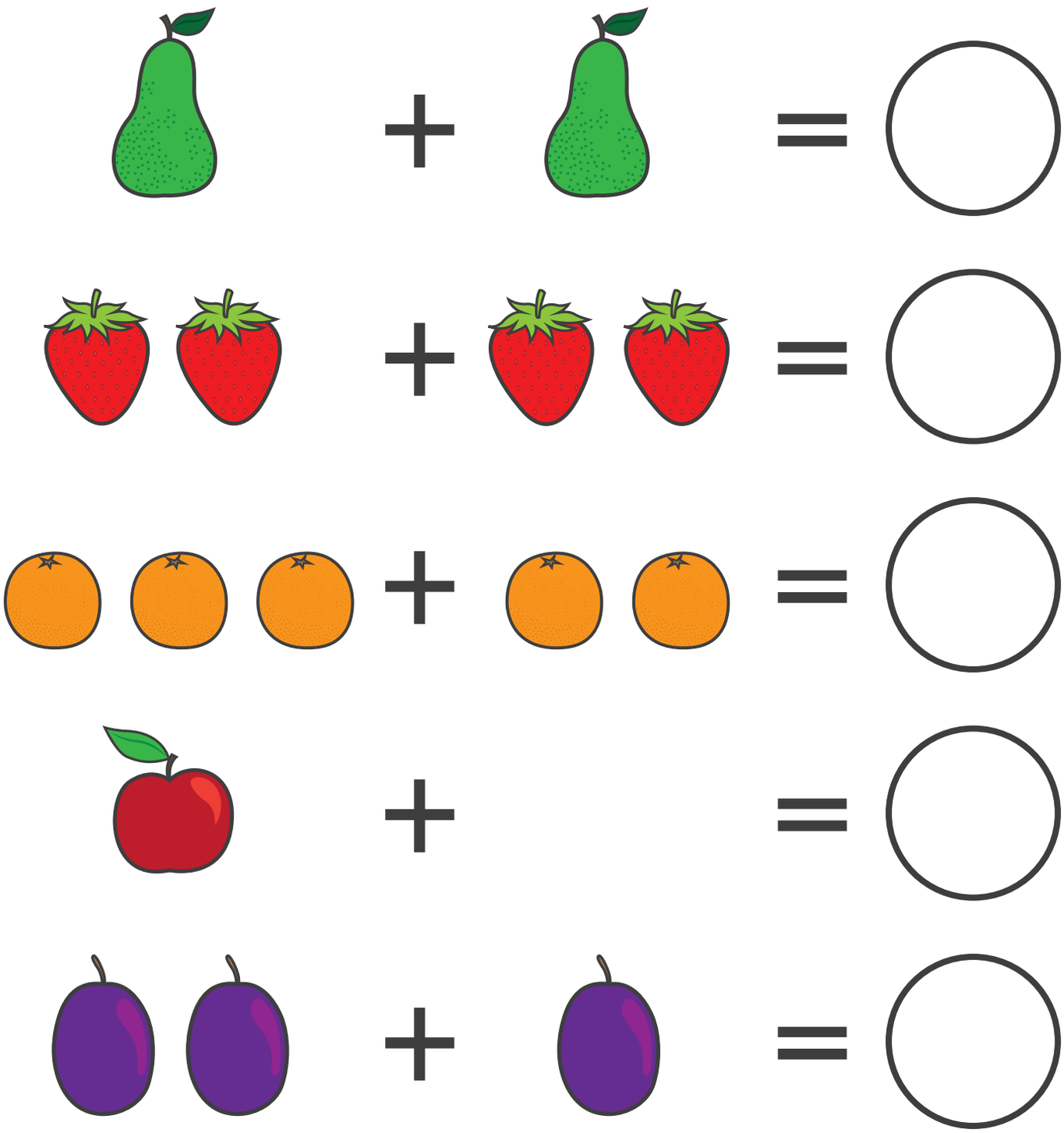

Write the answers in the circles