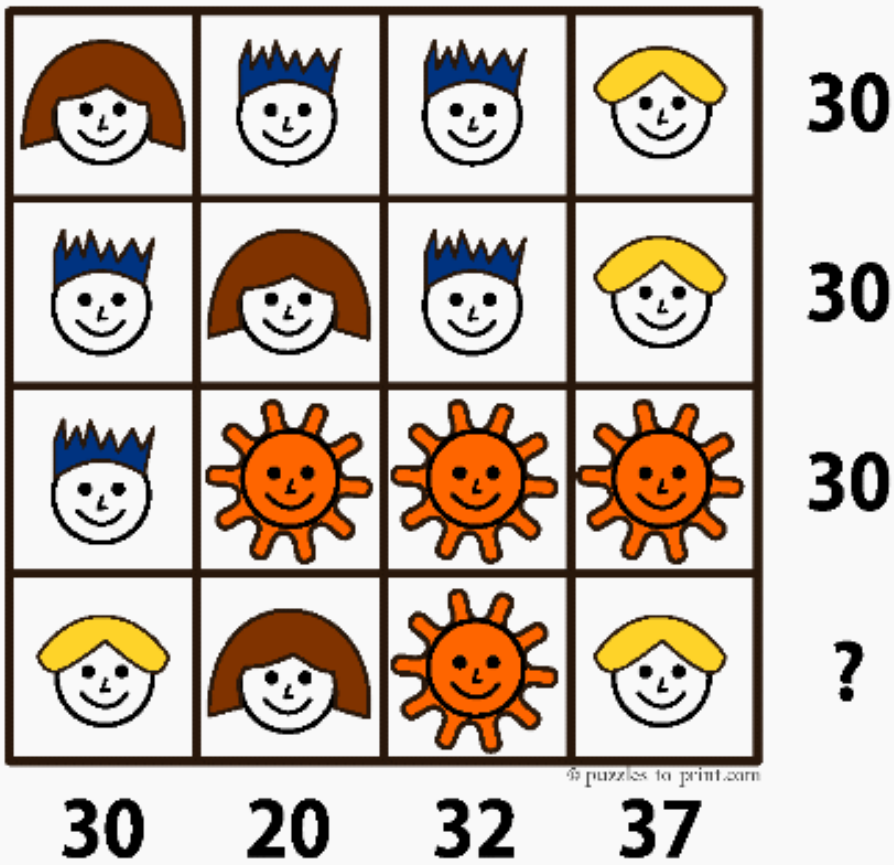

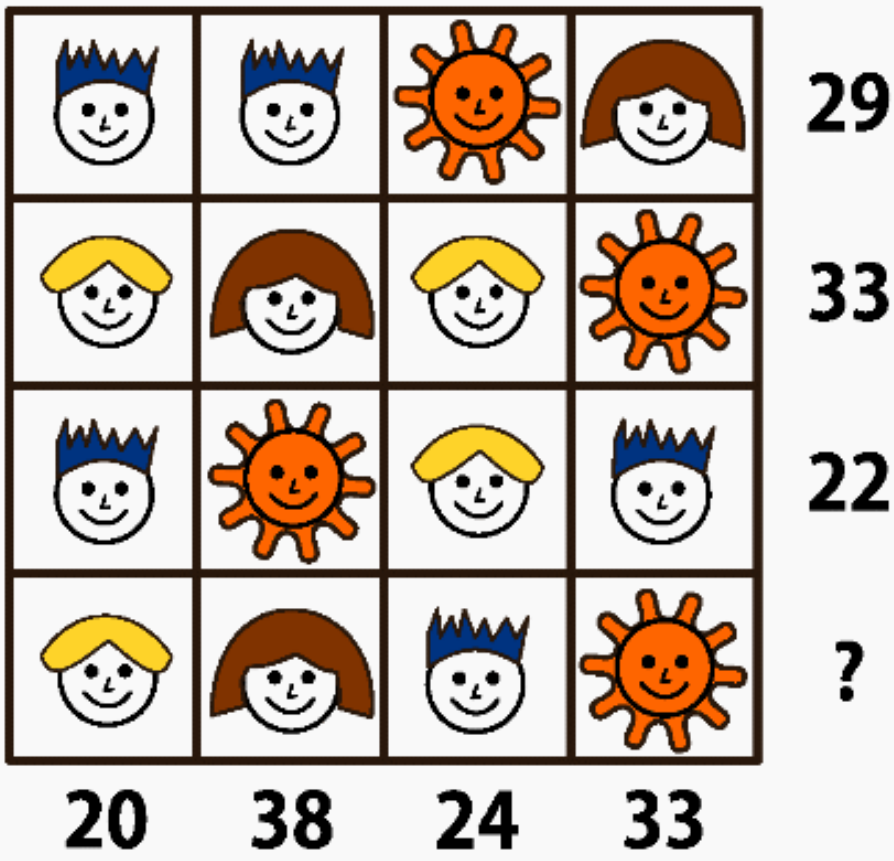

Each different face represents a different number. The sum of each row and column is given, except for one. Can you figure out the missing sum in these two puzzles? (The number represented by a particular face is not the same in the two different puzzles.)